몇 시일까요?

시각을 읽어보고 빈 칸을 채워 보세요.

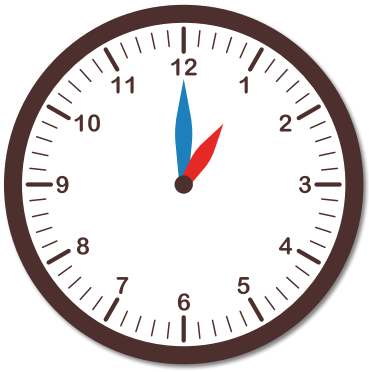

시

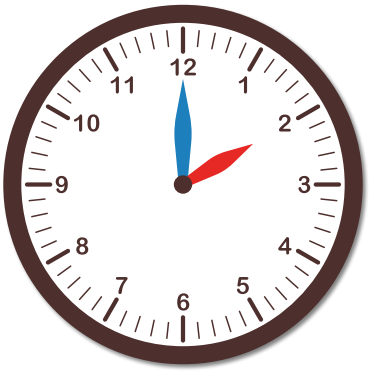

시

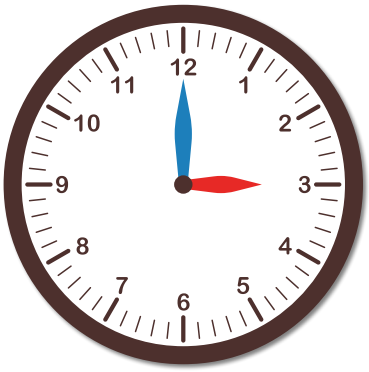

시

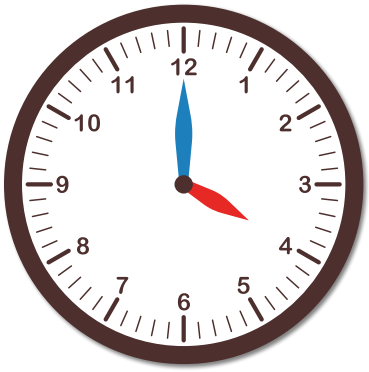

시

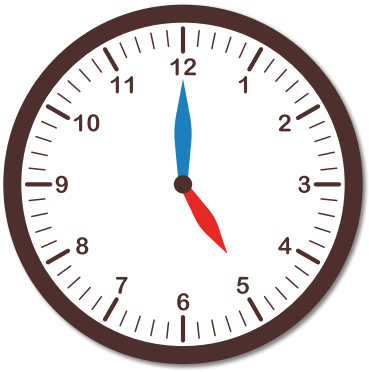

시

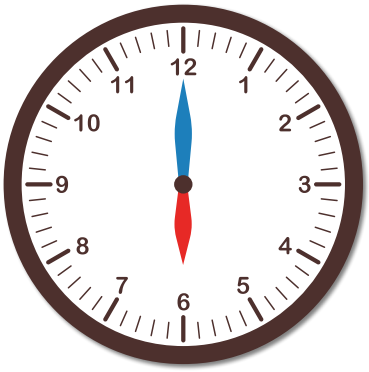

시

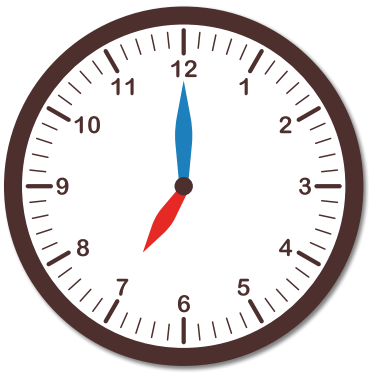

시

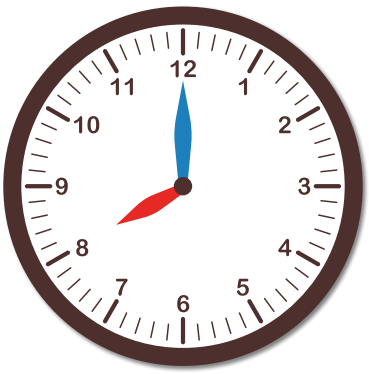

시

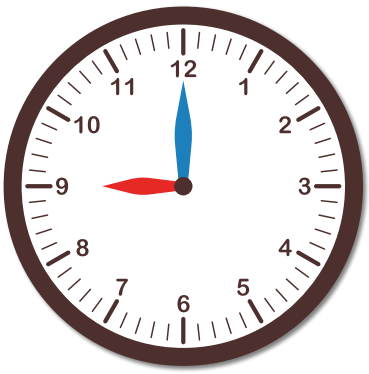

시

몇 시일까요?

시각을 읽어보고 빈 칸을 채우거나 시각을 직접 그리고 빈 칸을 채워 보세요.

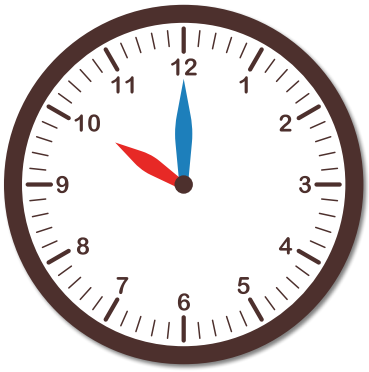

시

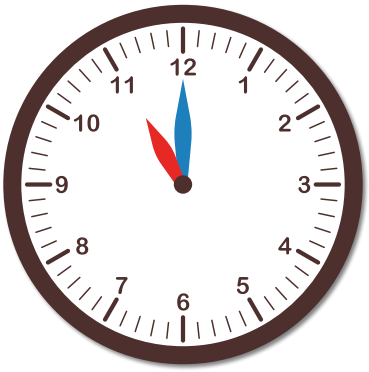

시

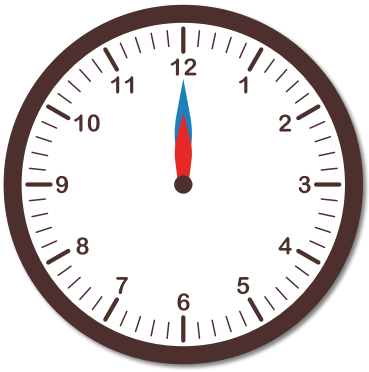

시

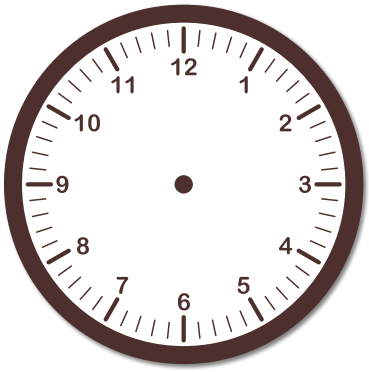

시

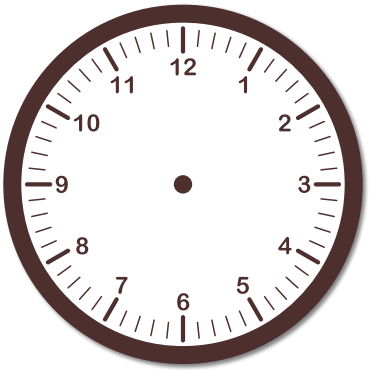

시

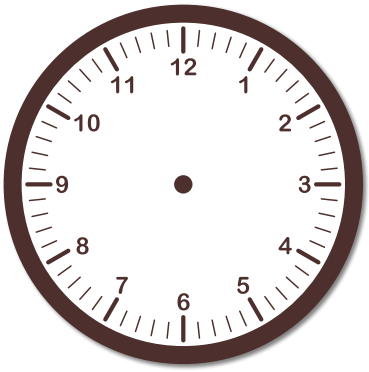

시

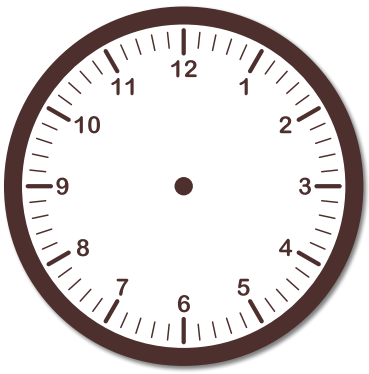

시

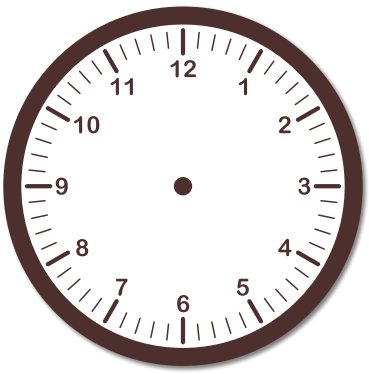

시

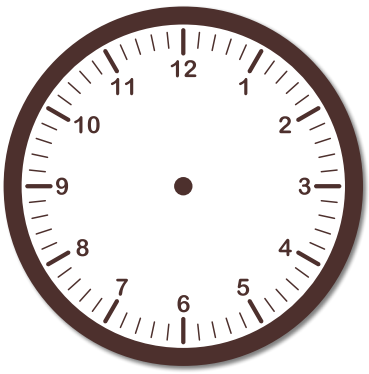

시

몇 시 몇 분 일까요?

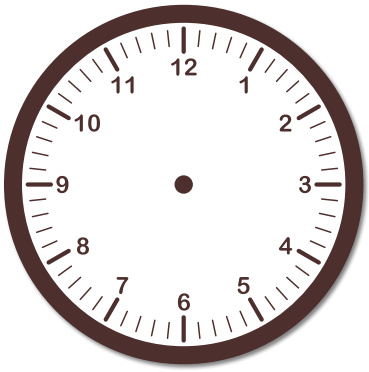

시각을 읽어 보고 시침과 분침을 그려 보세요.

4 : 10

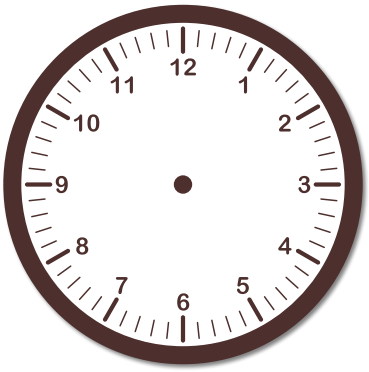

5 : 30

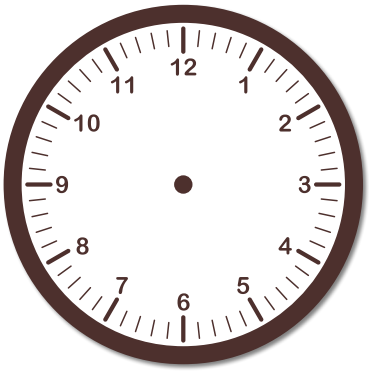

9 : 05

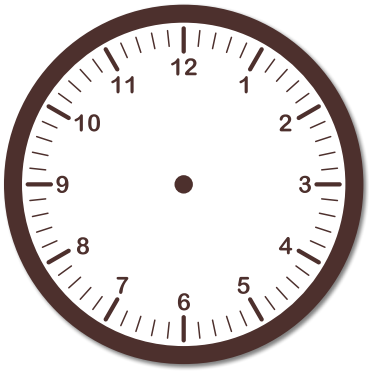

2 : 35

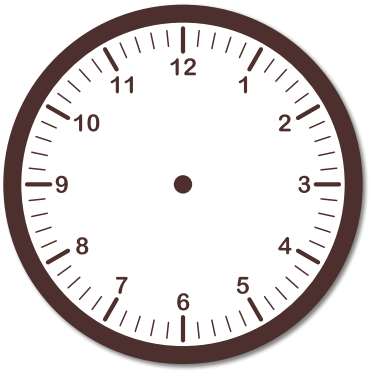

3 : 15

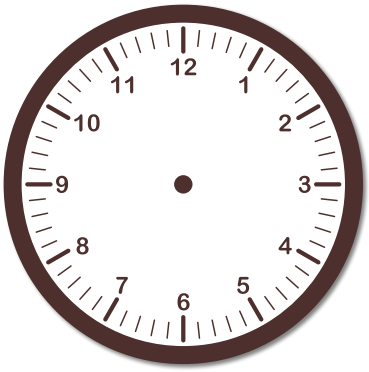

5 : 45

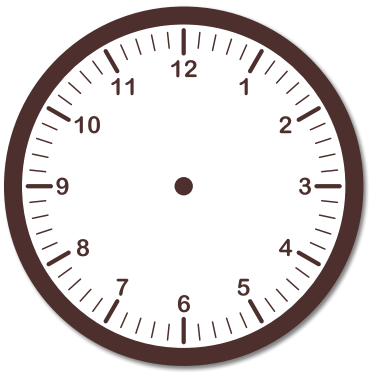

7 : 50

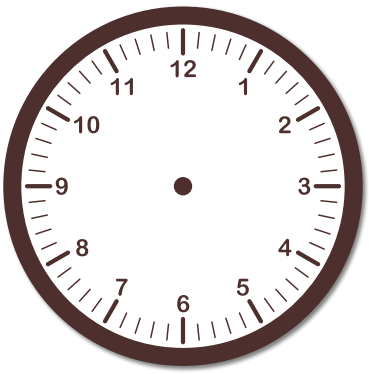

1 : 25

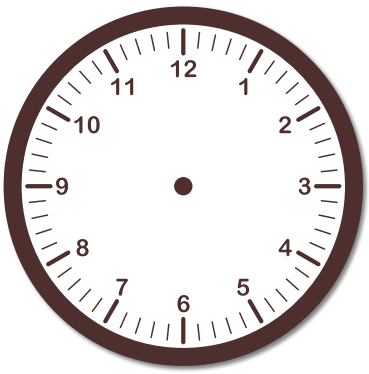

7 : 40

몇 시 몇 분 일까요?

시계의 시침과 분침을 그리고 시각을 읽어보고 빈 칸을 채워 보세요.

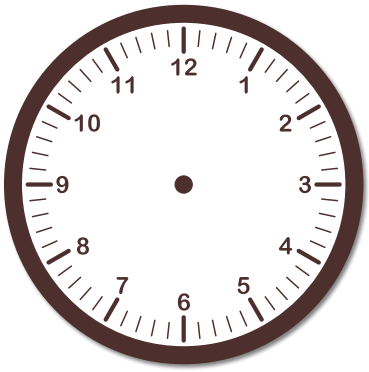

시 분

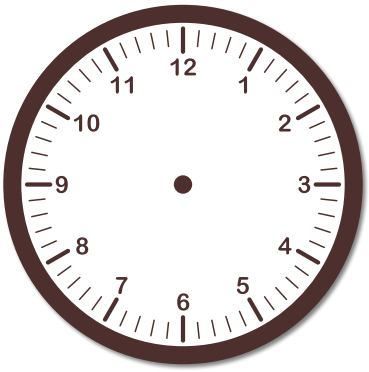

시 분

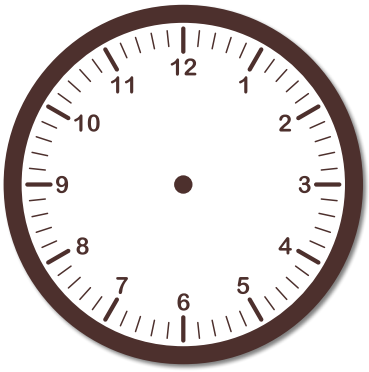

시 분

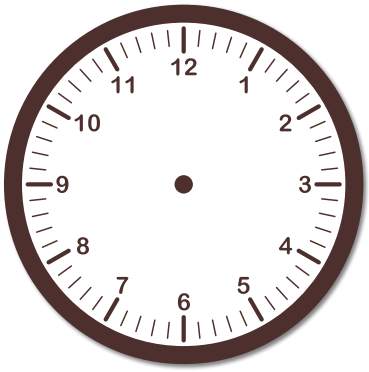

시 분

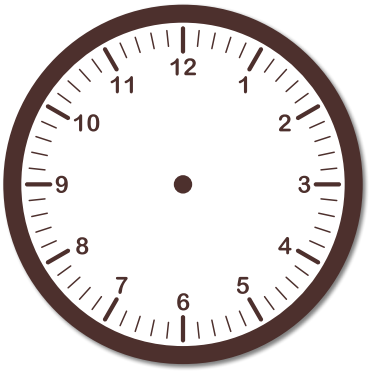

시 분

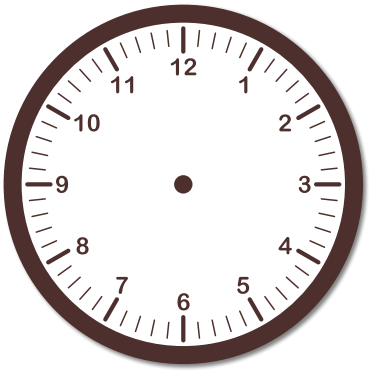

시 분

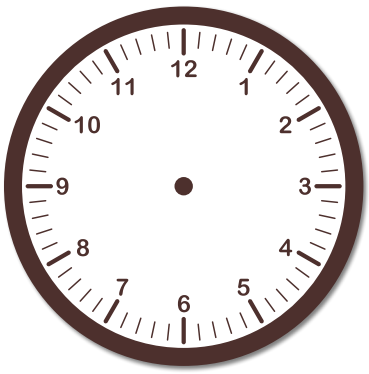

시 분

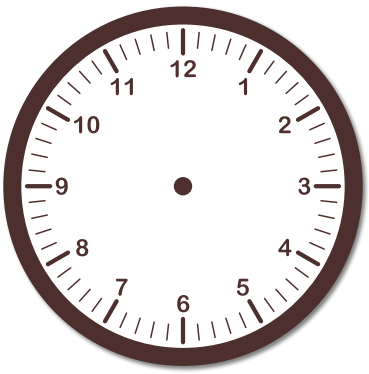

시 분

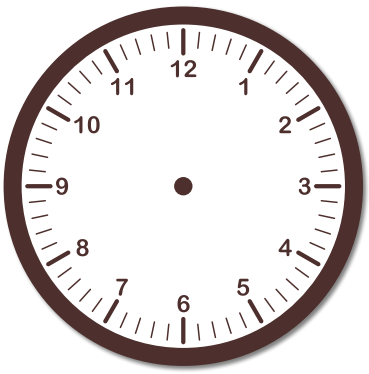

시 분

몇 시 몇 분 일까요?

시계 도장을 찍고 시침과 분침을 그려 보세요. 완성한 시각을 써 보세요.

시 분	시 분	시 분
시 분	시 분	시 분
시 분	시 분	시 분